COL·LEGI SANT JOSEP
ENGLISH DEPARTMENT

Primary 4th

What time is it?

1

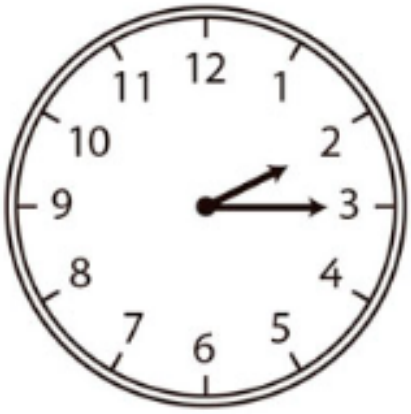

It's quarter past two.

2

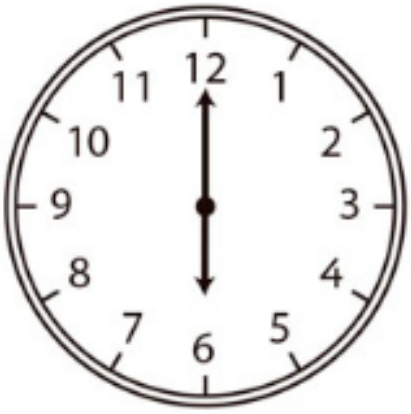

It's

5

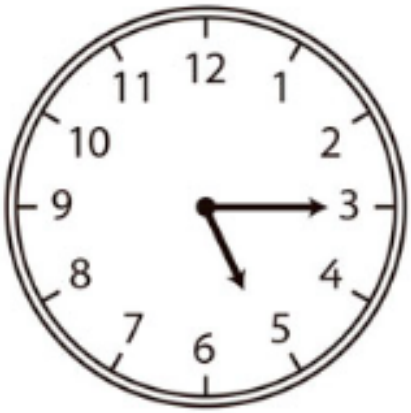

6

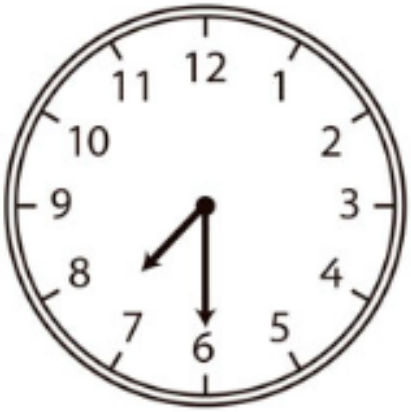

3

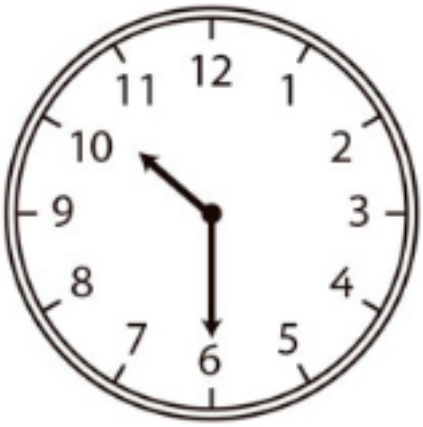
12
1
2
3
4
5
6
7
8
9
10
11

4

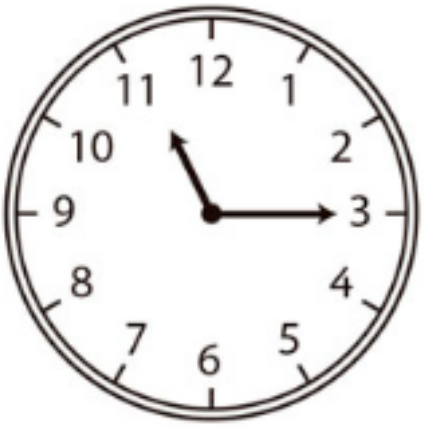
12
1
2
3
4
5
6
7
8
9
10
11

7

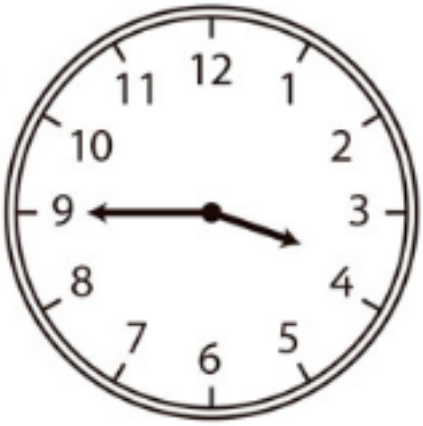
12
1
2
3
4
5
6
7
8
9
10
11

8

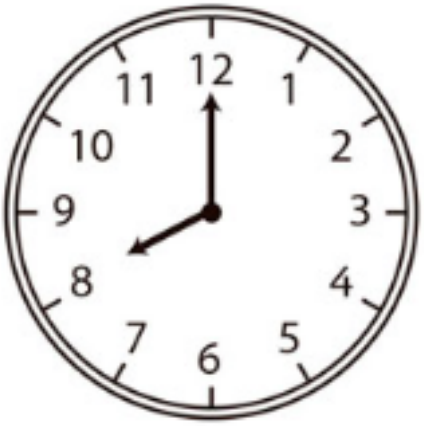
12
1
2
3
4
5
6
7
8
9
10
11

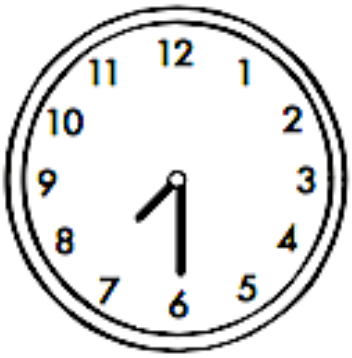

It's _____

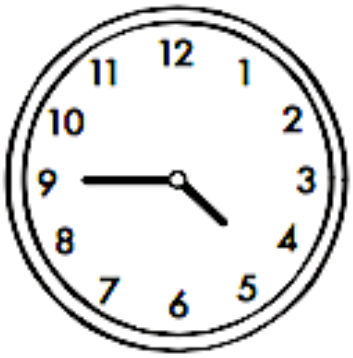

It's _____

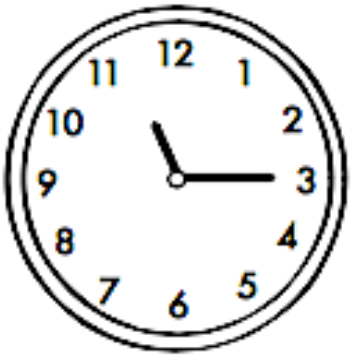

It's _____

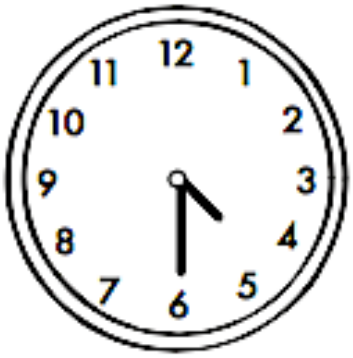

It's _____

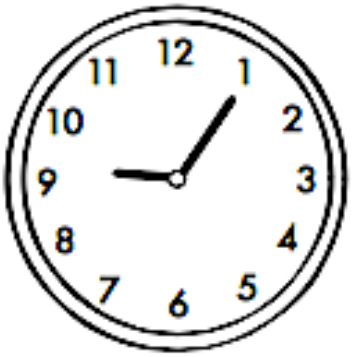

It's _____

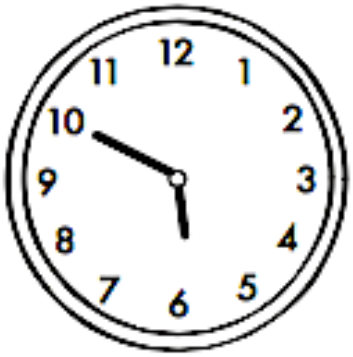

It's _____